# SUMMATIVE ASSESSMENT - III
# MODEL PAPER
# CLASS-X - SOCIAL STUDIES - PAPER - II
# ENGLISH VERSION

**Time : 2 hrs 45 min.** **PART - A & B** **Max. Marks : 40**

**Time : 2 hrs 15 min.** **PART - A** **Max. Marks : 30**

---

**Instructions :** 1. 15 minutes are allocated to read the question paper.
2. 2.30 hours allocated to write answers.
3. Part-A must be answered in a separate answer sheet.
4. Students can take Part-A (Question Paper) with them.
5. Map and Part-B (Bit Paper) should tag to the answer sheet and give them to the invigilator.

## SECTION - I

**Instructions :** 1. Write answers to the FOUR questions in one or two sentences.
2. Each question carries ONE mark. 4×1 = 4 marks

1. After first World War, though league of Nations was established to avoid the future wars, Second World War became inevitable. Write any two special context which led to this situation.

2.

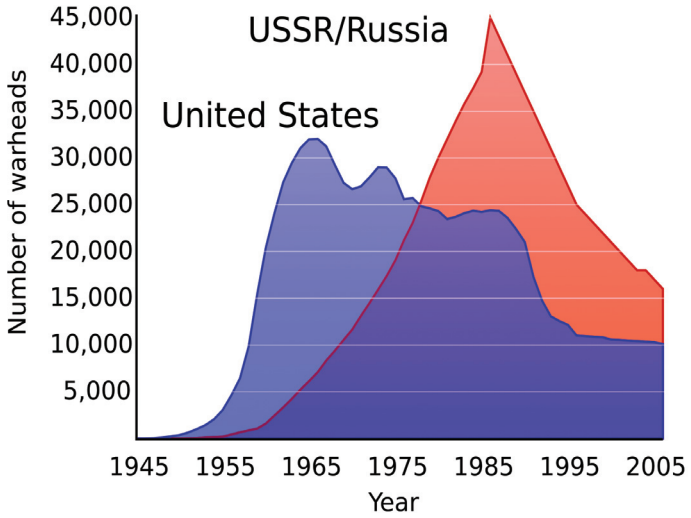

*Graph 1 : US and USSR nuclear stockpiles*

Observe the following line graph. In which decade USSR/Russia overcome United States for the first time in the manufacturing of nuclear stockpiles.

3. Draw the rough outline map of India and locate Bay of Bengal.

4. Though Hitler was the main responsible person for the Second World War, to which of his characteristics, the Germans got attracted ?

## SECTION - II

**Instructions :** 1. Write answers to the FIVE questions in one or two sentences.
2. Each question carries TWO mark. 5×2 = 10 marks

5. In the 20th Century which was famous as 'The Age of Extremes' worldwide economic breakdown was happpened due to 'the Great Depression'. Write the causes which led to this situation.

6. What are the means adopted by the Draft Constitution to keep India as a Federation and at the same time will have to maintain the unity of the country ?

7. Government has sanctioned funds to different works as a part of development of your village Panchayat. How do you get the information relating to these works ?

8. The main cause for the severe increase in the temperatures during the last summer - scientists discovered that the pollution causes the depletion of the protective ozone layer in the atmosphere which is important to absorb harmful rays of sun. In this context, what do you suggest to protect the ozone layer ?

9. What is your opinion about the decisions made by Mount Botton in February 1947 before independence.

## SECTION - III

**Instructions :** 1. Write FOUR questions given below.
2. You have internal choice for this section.
3. Each question carries FOUR marks. 4×1 = 4 marks

10. The Socialist Revolution in Russia had been generated from the severe dissatisfaction of the workers and farmers. What were the changes brought in the conditions of the workers and farmers after this revolution? Explain the effort of Stalin in this direction.

(OR)

What were the two important political parties originated in China during 20th Century? Explain the social and economic changes brought by these parties in China.

11 Read the following paragraph and answer the question given below.

"The French colonisers like the British were convinced that the people of the colony were incivilised and the objective of their rule was to bring the benefits of modern civilisation. Education was seen as one way to civilise the 'natives' ".

Q : "The ruling European powers behaved in an uncivilized way with the people of colonies, claining that it is their responsibility to civilize them"- comment.

(OR)

"In 1992, the then Prime Minister P.V. Narasimha Rao introduced the 'Economic Liberalisation Policy'. The measures taken in this brought in foreign goods and forced Indian Business to complete with global manufacturers. It also led to the setting up of industries and business by foreign companies in India"

Q : "Indian Economic Liberalisation Policy is a knife which has two sharpen edges". Comment.

12. Observe the following table and answer the questions given below.

*Coalition Governments and some political parties from 1980's*

| Governing Parties (National Front 1989-1990) | Governing Parties (United Front 1996-1998) | Governing Parties (National Democratic Alliance 1998-2004) |
|---|---|---|
| JD; DMK; AGP; TDP ; Jammu & Kashmir National Conference (JKNC) | JKNC ; TDP; TMC; CPI; AGP; DMK; MGP; Samajwadi Party | JDU; SAD; AIADMK, JKNC; Trinamool Congress; Biju Janata Dal ; Shiva Sena ; |
| **Supporting Parties** | **Supporting Parties** | **Supporting Parties** |
| CPM; CPI, BJP | CPM | TDP |

This is not a complete list of political parties that either supported for were part of the government. Often we have listed only those parties that had more 5 or MPs

A. When was the first coalition govenment formed in India ?

B. Which party was a partner of Government in all the three Coalition Governments ?

C. To which State Trinamoel Congress belongs to ?

D. What is the difference between, political parties becoming partners in the Coalition Governments and supporting the Governments.

(OR)

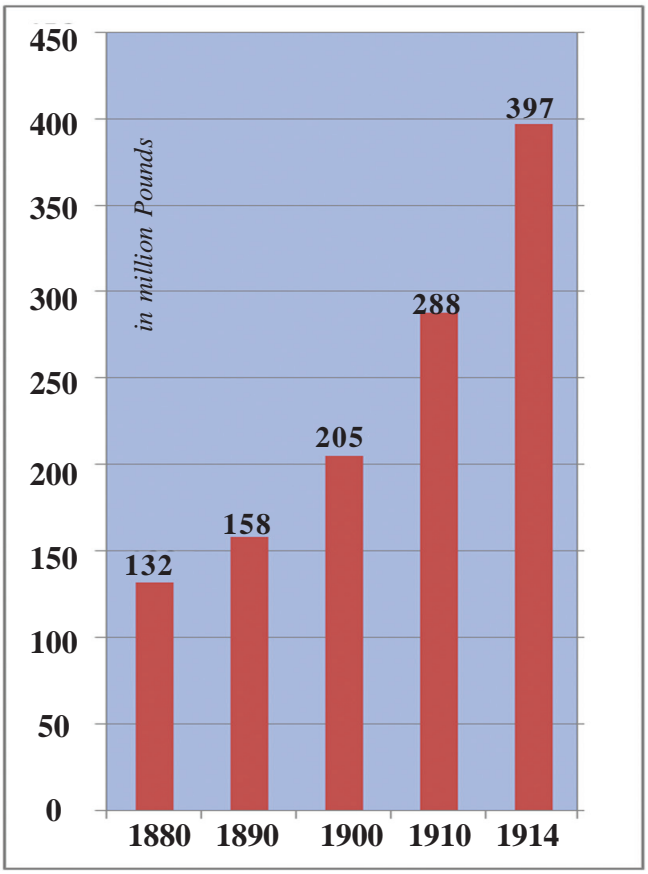

*Graph 2 : The Armaments Race*

Observe the following Bar Graph and answer the questions given below.

Military expenditure by great powers (Germany, Austria-Hungary, Great Britain, Russia, Italy and France 1880-1914 (source The Times Atlas of World History, London 1978)

A. Prepare a table with the information given in the above Bar Graph. 2m

B. Mention names of the six countries which increases 300% of investment on miletary from 1882-1914.

C. What is the relation ship between industrialisation and armaments race?

13. Read the following paragraph.

After the republican revolution of Sun Yat-sen in China, the Vietnamese too were inspired to establish a republican and democratic rule in Vietnam. Many students now went to China, France and later to USSR to study and learn about new political ideas.

Locate the countries mentioned in the above paragraph on the given world map.

(OR)

Locate the following on the World Map given,

A. The ocean in which Japan is existing.

B. The nearest group of islands to Taiwaan

C. The country in which Bolshvik Revolt broke out.

D. The city in which UNO head quarters situated.

# SUMMATIVE ASSESSMENT - III
# MODEL PAPER
# CLASS-X - SOCIAL STUDIES - PAPER-II
# (ENGLISH VERSION)

**Time : 2 hrs 45 min.** **PART - A & B** **Max. Marks : 40**

**Time : 30 min.** **PART - B** **Max. Marks : 10**

| A.S. | Conceptual Understand-ing | R. the text U. and Interpreta-tion | Informa-tion Skills | Reflection on contem-porary issues and questioning | Mapping Skills | Appreciation and Sensitivity | Total |
|---|---|---|---|---|---|---|---|
| Question No. | 1, 5, 6, 10 Part B: 14-27 | 11 | 2, 12 Part-B: 28, 29 | 7, 8 | 3, 13 Part-B: 32, 33 | 4, 7, 9 Part B: 30, 31 | 13 Part B: 20 |
| Marks | | | | | | | |
| Grade | | | | | | | |

**Instructions :** 1. Write the CAPITAL LETTERS showing the correct answer for the following questions in the brackets provided against each question.

2. Each question carries $^1/_2$ mark.
3. Answer all the questions.
4. Answers are to be written in the question paper only.
5. Marks will not be awarded in case of any over writing and rewriting or erased answers.

## SECTION - IV

**Instructions :** 1. Answer all questions.

2. Each question carries 1/2 mark. 20×1/2 = 10 marks

14. Which of the following is not the aim of the United Nations ? ( )

A) Establishing peace B) Protecting Human Rights

C) Co-ordinating the two power blocks D) Encouraging social prosperity

15. The results of 1929 Great Depression ( )

A) Falting prices B) Closing industries

C) Decrease in purchasing power of people D) All the above

16. Match the following : ( )

| | | |
|---|---|---|
| 1. Sun-yet-Sen | ( ) | (a) Environmentalist |
| 2. Ho-Chi-Min | ( ) | (b) Founder of Modern China |
| 3. Ken-Saro-Viva | ( ) | (c) Long March |
| 4. Mao-Zedong | ( ) | (d) Vietnam |

A) 1-a, 2-b, 3-c, 4-d B) 1-b, 2-d, 3-a, 4-c

C) 1-d, 2-c, 3-a, 4-b D) 1-d, 2-a, 3-c, 4-b

17. Nigeria was the colony of this country ( )

A) Britain B) France C) Germany D) Spain

18. Arrange the following incidents in a chronological order ( )

1. Formation of Indian Constituent Assembly
2. Quit India Movement
3. Formation of Muslim League
4. Indian Independence

A) 1, 2, 3, 4 B) 3, 2, 1, 4 C) 3, 1, 4, 2 D) 4, 3, 1, 2

19. The main purpose of Tebhaga Movement ( )

A) Cancellation of farmer's debts B) Distribution of land to the farmers

C) Giving 2/3 land tenancy D) Eradication of bonded labour

20. Which of the following is correct ( )

1. Indian Constitution provides single citizenship to all Indians.
2. In Indian Federation, there are dual political systems but not dual judiciary systems
3. No scope for the amendment of Indian constituion

A) Only 1 is true B) Only 2 is true C) 1, 2, 3 are true D) 1, 2 are true

21. Whom of the following were not the members of the states re-organisation committee - 1953? ( )

A) Jawaharlal Nehru B) Fayal Ali C) K.M. Fanikkar D) Hridaynath Kunjru

22. The main aim of 42nd Constitutional Amendment ( )

A) Making no scope for the judiciary in election disputes

B) Strengthening the Central Government comparing to the State Government

C) Making the judiciary as sub-ordinate to the Parliament

D) All the above

23. Which is the National Party ( )

A) Telugu Desam B) Congress

C) YSR Congress D) Asom Gana Parishad

24. Who started the Telecom Revolution in India ? ( )

A) Indira Gandhi B) P.V. Narasimha Rao

C) Rajiv Gandhi D) Man Mohan Singh

25. Suey Canal passes through this country ? ( )

A) Egypt B) Somalia C) Soudi Arabia D) Turkey

26. The anti-arrack movement took place in this state ( )

A) Manipur B) Madhya Pradesh

C) Asom D) Andhra Pradesh

27. Who are not entitled to get benefit for free legal service ( )

A) Persons whose annual income is more than one lakh

B) Members of schedule caste or schedule tribe

C) Industrial workers

D) Women and children

Read the paragraph given and answer the questions 28 and 29.

"When India become independent the cold war had just begun and the world was being polarised into countries in the US or USSR camp. Jawaharlal Nehru followed a policy of not joining either camp and tried to maintain an equidistant and independent position in foreign policy.

28. The communist block was led by ..... ( )

A) USA B) USSR C) India D) Britain

29. The country that followed non-alignment policy ( )

A) Britain B) India C) USA D) USSR

30.

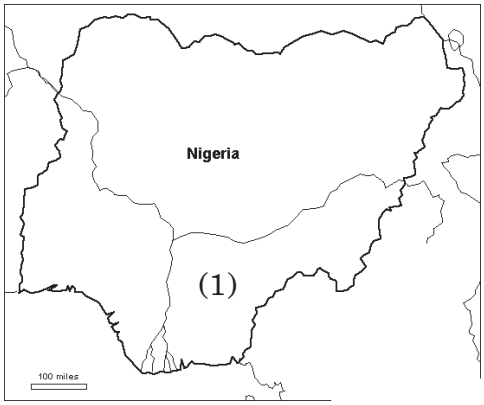

The name of the tribe that lives in the marked (1) area ( )

A) Srilanka

B) Nepal

C) Pakistan

D) India

31.

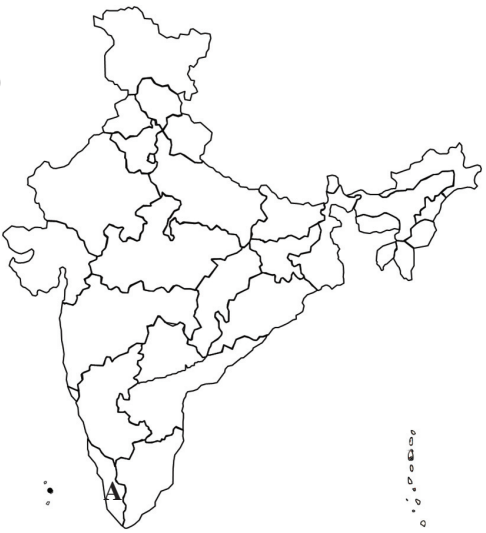

The movement took place in the marked (A) location of the given India Map ( )

A) Silent Valley Movement

B) Meira Paibi Movement

C) Chipko Movement

D) Narmada Bachavo Andolan

32. Which of the following do you agree with in the context of civil rights, and other movements. ( )

A) Movement should be peaceful

B) Women should be avoided

C) The aims of the movements will be fulfilled by practicing violent methods

D) None of the above

33. The citizens of USA refused to fight war against Vietnam. This is appreciable because ( )

A) They do not want to participate in an unjust war.

B) They respect the human rights of Vietnamies.

C) The citizens of USA felt that it is against self .

D) All the above